RESPIRATORY SYSTEM

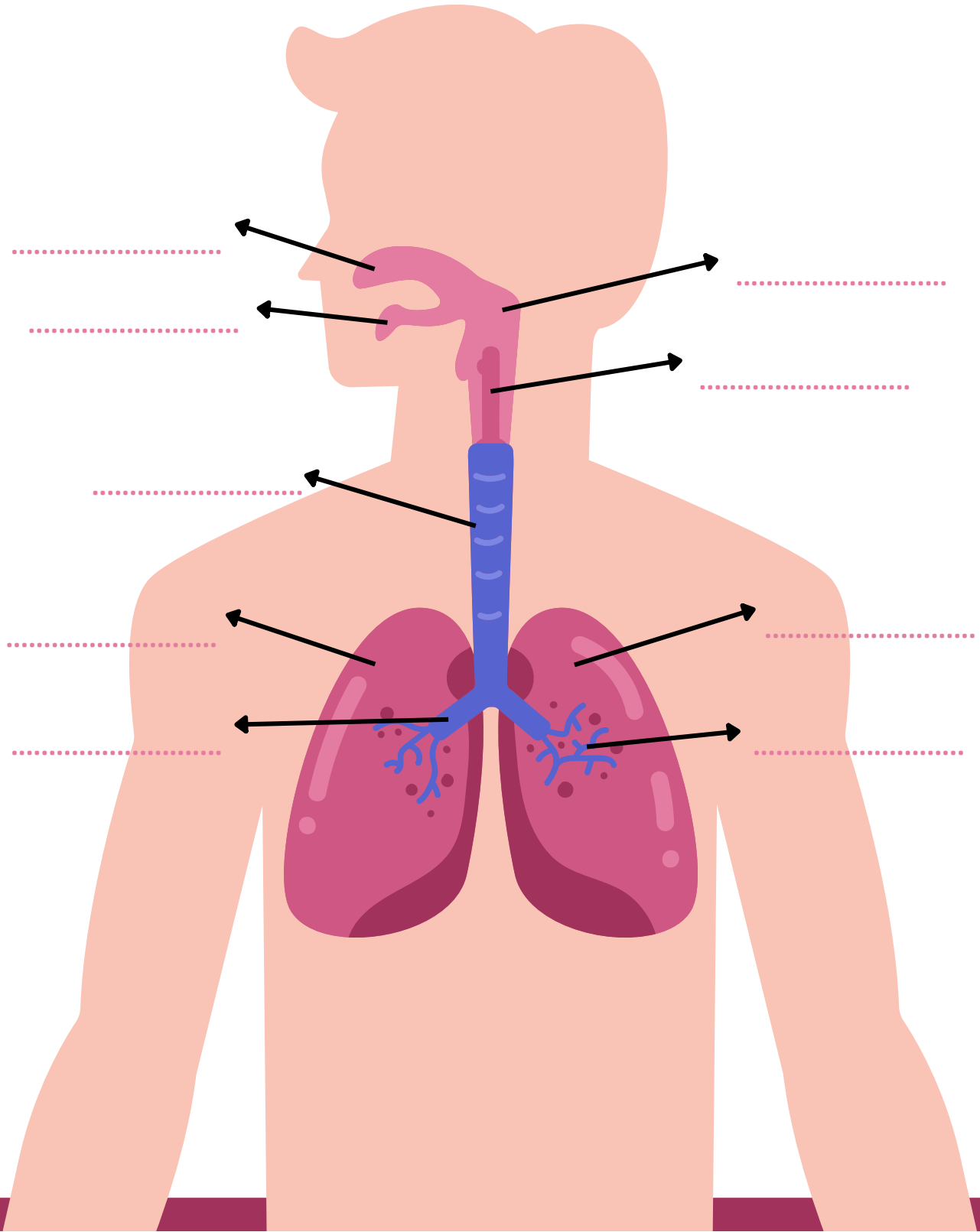

Fill in the blanks with the words in the box.

nasal cavity / left lung / larynx / oral cavity right lung / bronchi / trachea / bronchioles / pharynx

PARTS OF THE DIGESTIVE SYSTEM

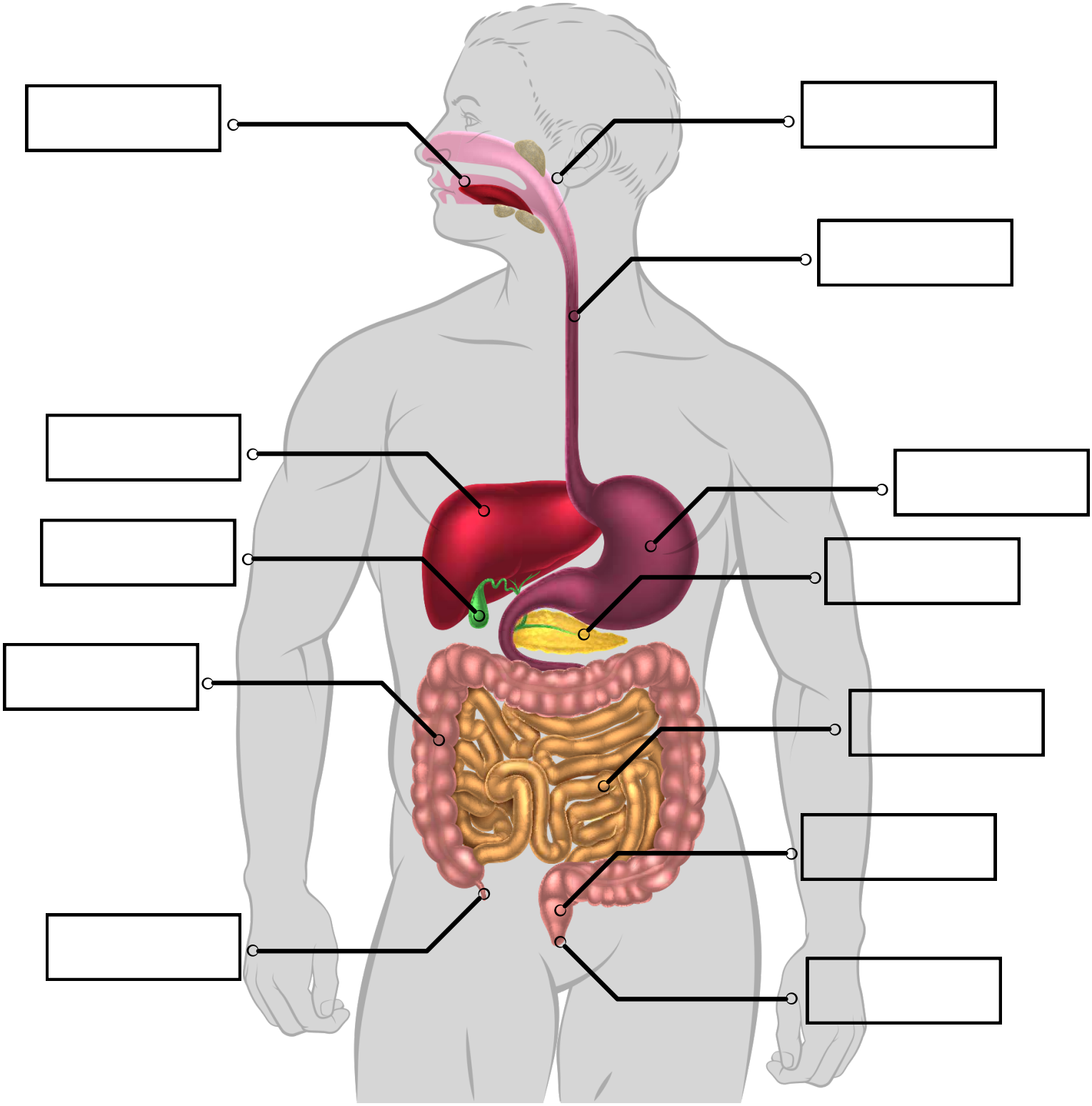

Label the different parts of the digestive system and write the correct answer in the box provided.

SKELETAL SYSTEM

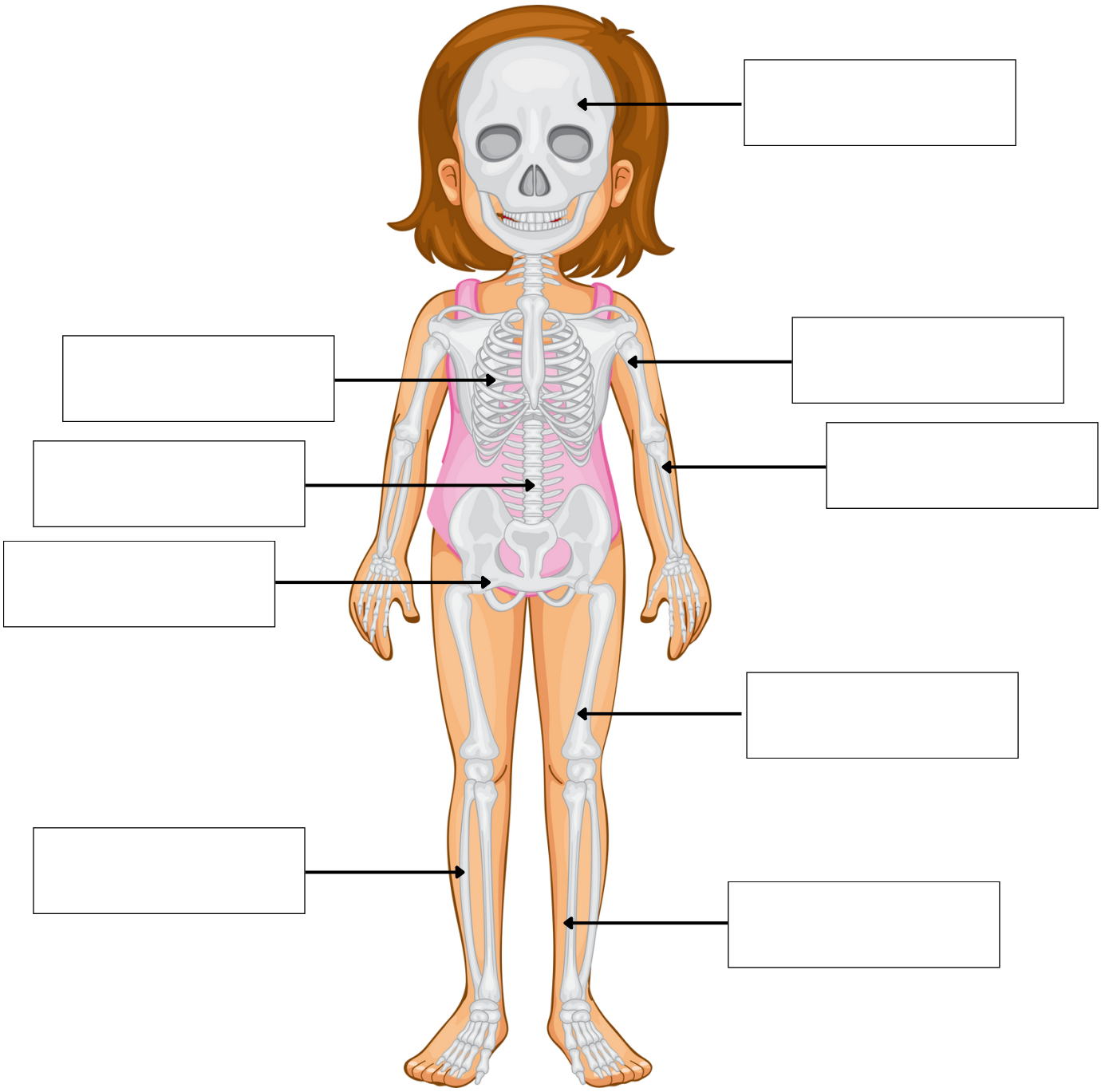

Label the image using the following word bank:

skull	rib cage	tibia
humerus	spine	pelvis
radius	femur	fibula

SOLUTION SHEET

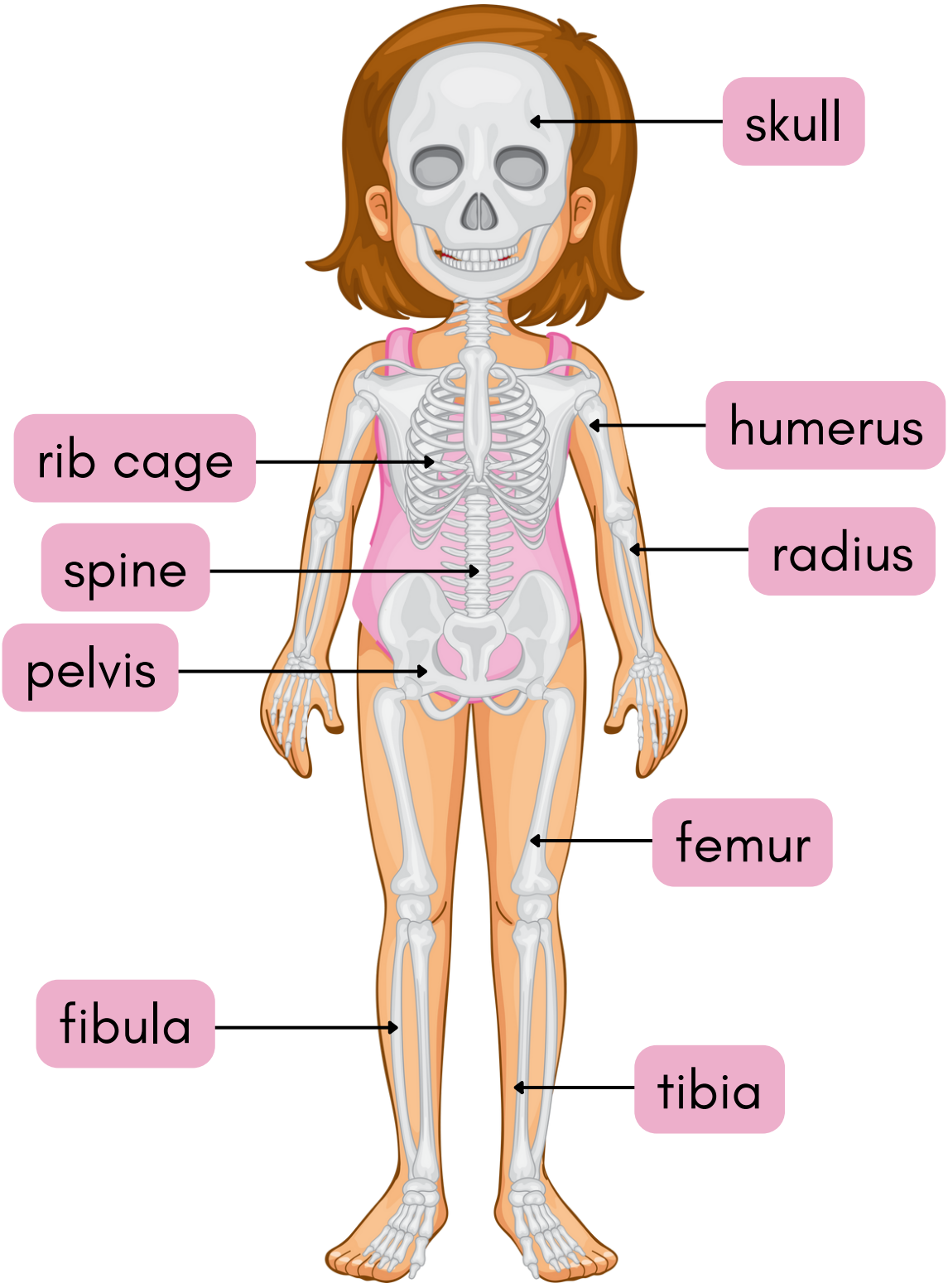

Name: _____ Date: _____

The Skeletal System

Look at the pictures and circle the correct words

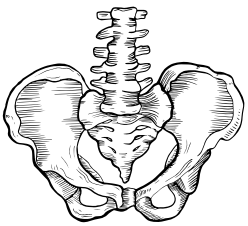 Pelvis / Vertebrae	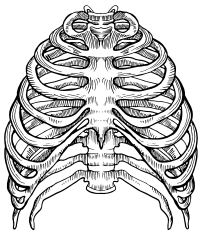 Jaws / Ribs
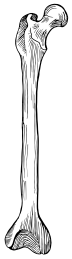 Patella / Femur	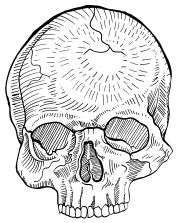 Fibula / Skull
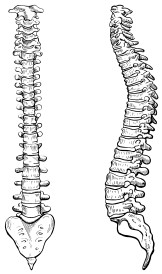 Spine / Pelvis	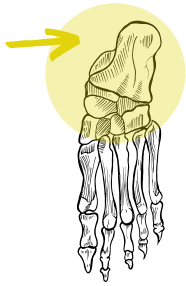 Tarsals / Tibia
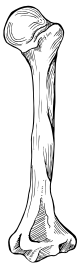 Scapula / Humerus	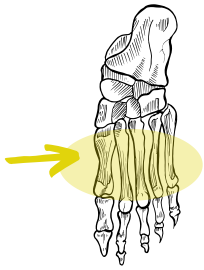 Metacarpals / Metatarsals
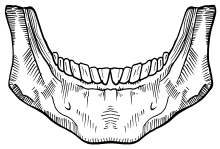 Mandible / Skull	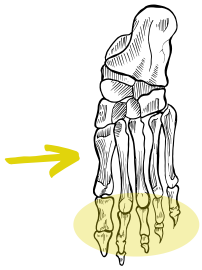 Sternum / Phalanges

Name: _____ Date: _____

The Skeletal System

Look at the pictures and circle the correct words

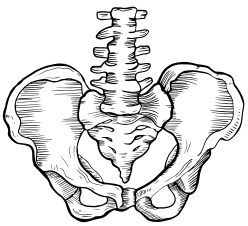	Pelvis Vertebrae	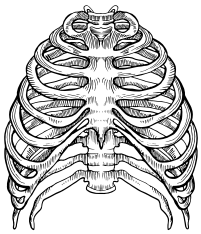	Jaws Ribs
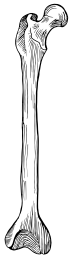	Patella Femur	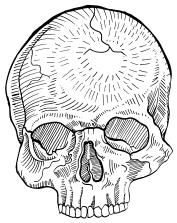	Fibula Skull
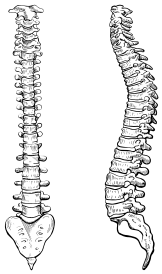	Spine Pelvis	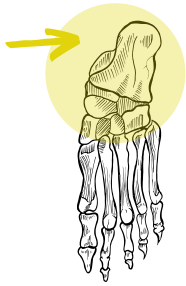	Tarsals Tibia
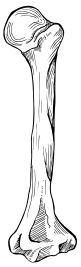	Scapula Humerus	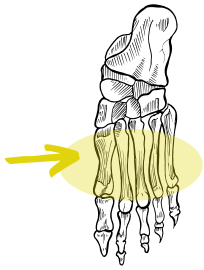	Metacarpals Metatarsals
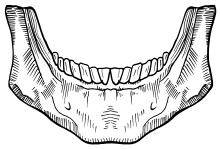	Mandible Skull	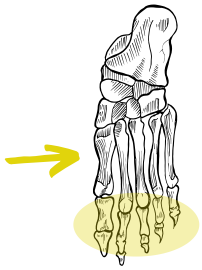	Sternum Phalanges

Name: _____ Date: _____

The Skeletal System

Look at the pictures and circle the correct words

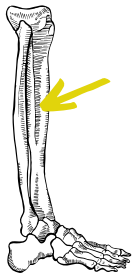 Pelvis / Tibia	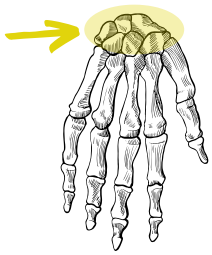 Carpals / Ulna
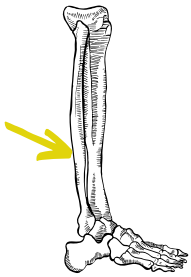 Fibula / Humerus	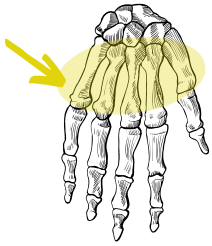 Metacarpals / Clavicle
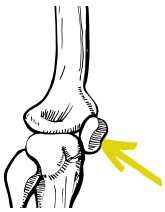 Rib / Patella	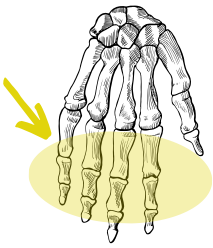 Metatarsals / Phalanges
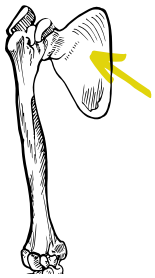 Sacrum / Scapula	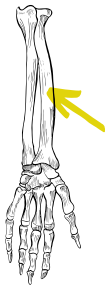 Radius / Ilium
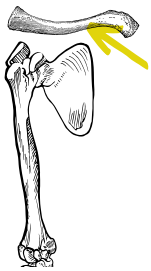 Clavicle / Femur	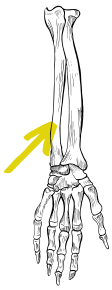 Humerus / Ulna

Name: _____ Date: _____

The Skeletal System

Look at the pictures and circle the correct words

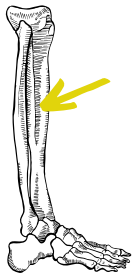 Pelvis / Tibia	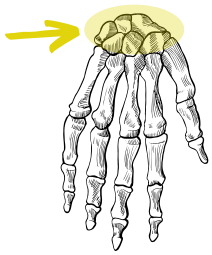 Carpals / Ulna
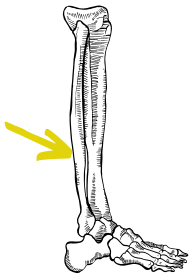 Fibula / Humerus	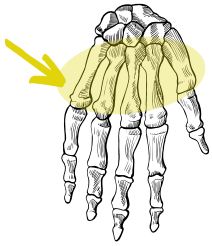 Metacarpals / Clavicle
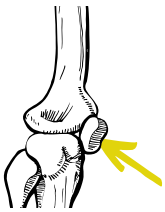 Rib / Patella	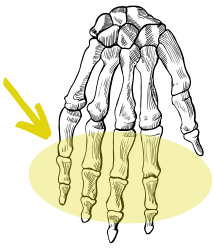 Metatarsals / Phalanges
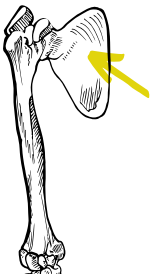 Sacrum / Scapula	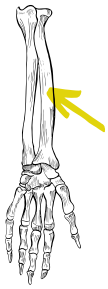 Radius / Ilium
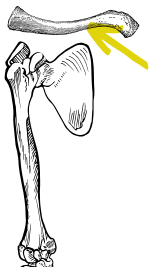 Clavicle / Femur	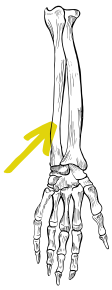 Humerus / Ulna